To add 2 two digit numbers.

raw dienes or use the method I have just shown you to add these numbers together
versal).

+ 35 = 59

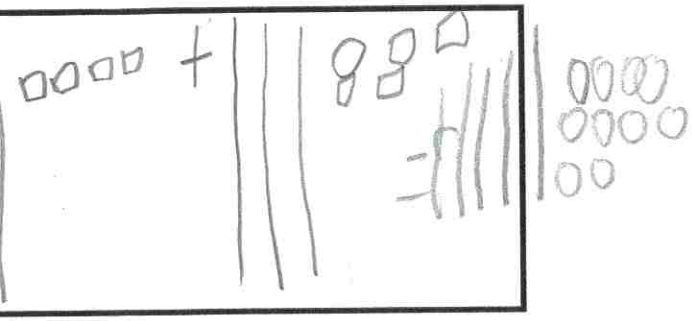

21 + 62 = 83

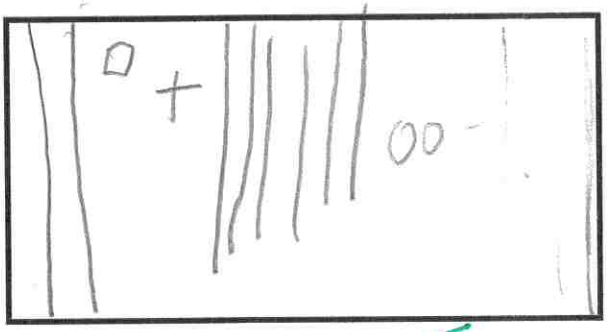

+ 31 = 87

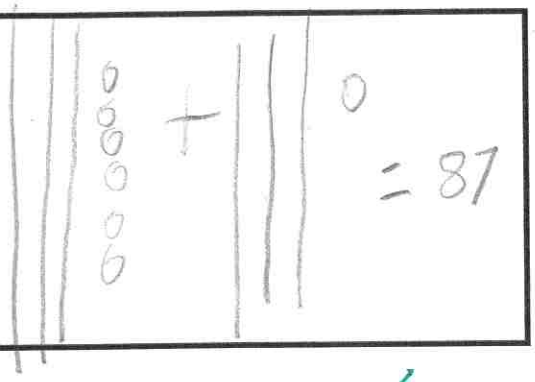

45 + 33 = 78

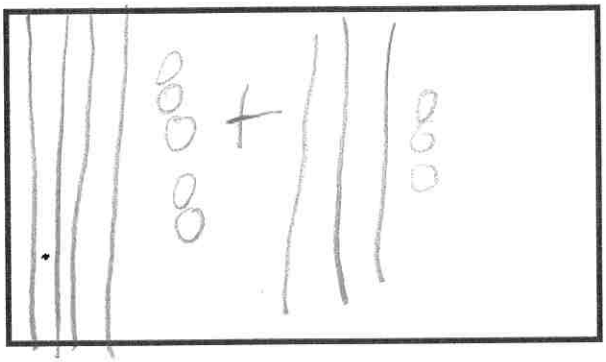

+ 35 = 99

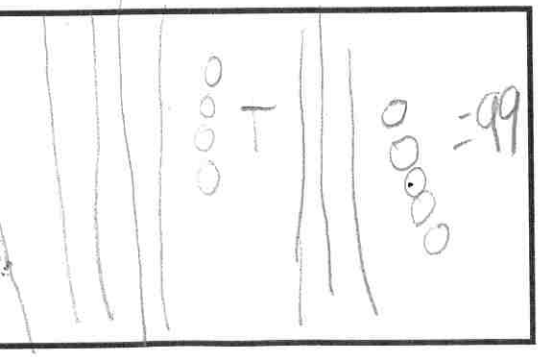

28 + 21 = 49

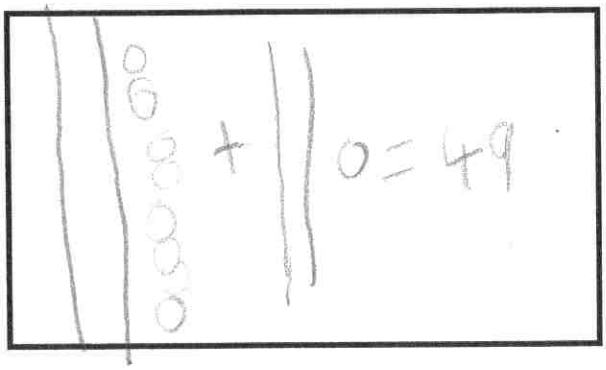

+ 44 = 98

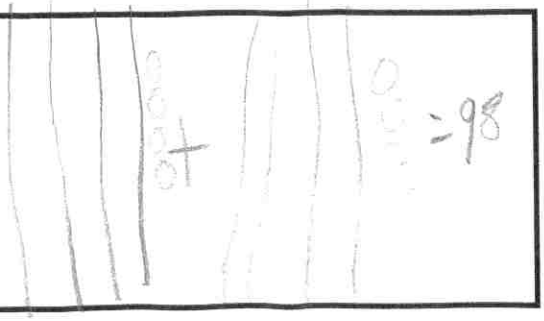

63 + 26 = 89

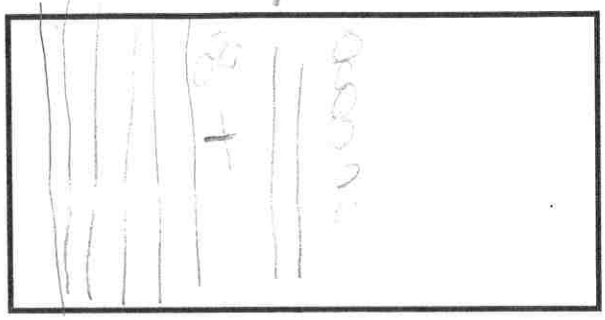